Name: _____ Block: _____

Solving Inequalities Quiz

Directions: Solve and graph the following inequalities.

1. $y - 3 \leq 10$	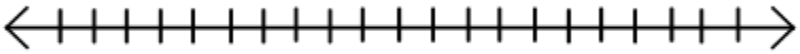
2. $n + 4 \geq 9$	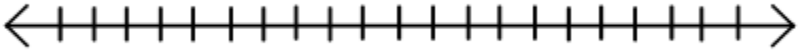
3. $8d < 24$	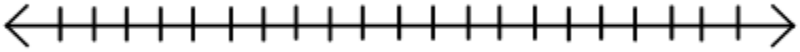
4. $17 + r > 20$	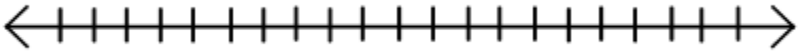
5. $c - 12 \geq 13$	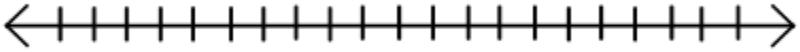
6. $5a < 20$	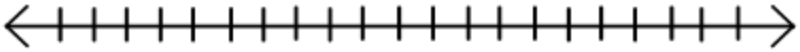
7. $\frac{w}{7} \geq 10$	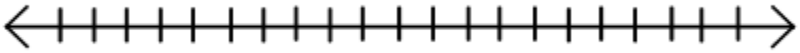
8. $2q < 22$	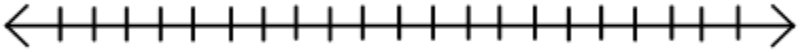

Name: _____ Block: _____

9. $\frac{a}{2} < 4$	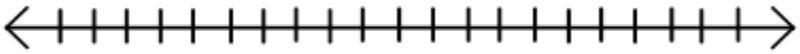
10. $\frac{1}{4} + r > \frac{3}{4}$	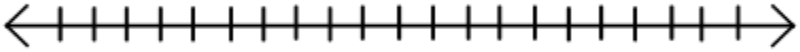
11. $4a < 40$	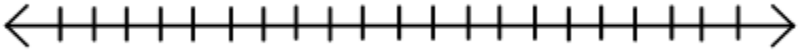
12. $3a > 15$	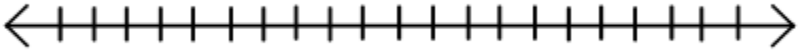
13. $7p \geq 49$	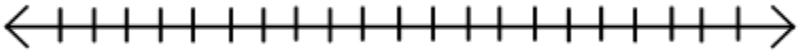
14. $a - 7 > 21$	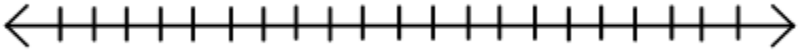
15. $5 > m - 7$	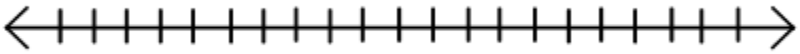